nombre

curso fecha

PAUTA DECIMALES EN LA RECTA NUMÉRICA

I. Lea y escriba los números que señalan las flechas.

1)

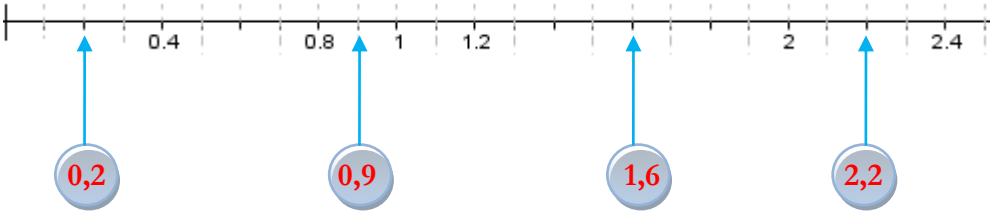

2)

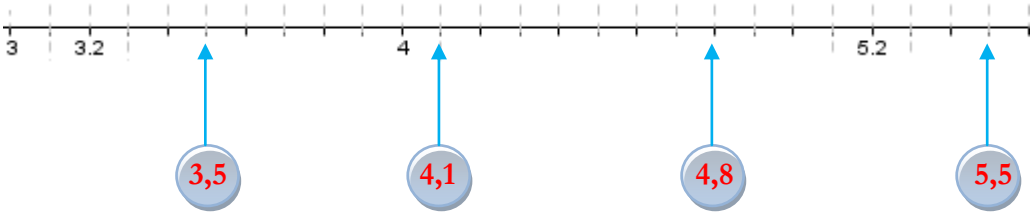

3)

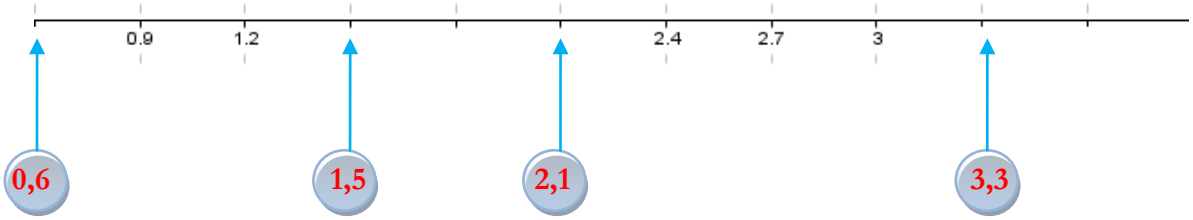

4)

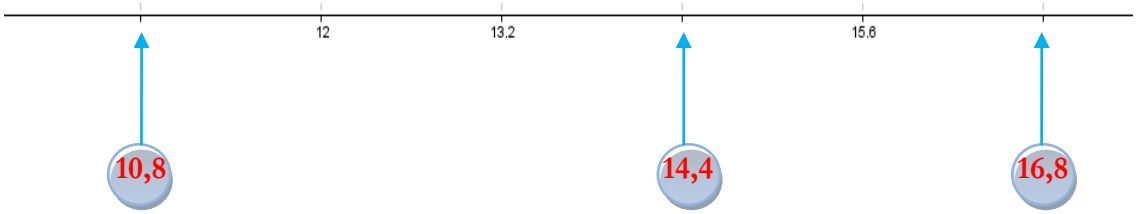

II. Ordene los decimales anteriores de forma **decreciente** (mayor a menor).

1) 2,2 , 1,6 , 0,9 , 0,2

2) 5,5 , 4,8 , 4,1 , 3,5

3) 3,3 , 2,1 , 1,5 , 0,6

4) 16,8 , 14,4 , 10,8

III. Para cada decimal dado, ubíquelo en la recta numérica, según corresponda

1)

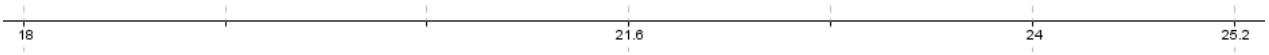

20,4

20,4

2)

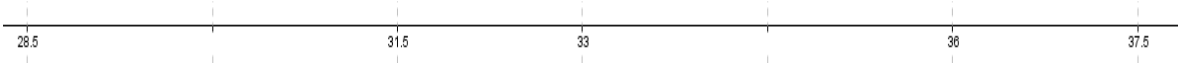

34,5

34,5

3)

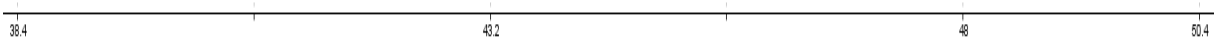

40,8

40,8

4)

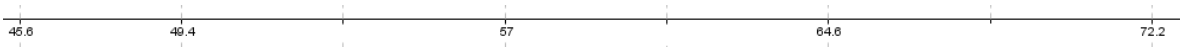

53,2

53,2

Elaborado por Paola Ramírez G.